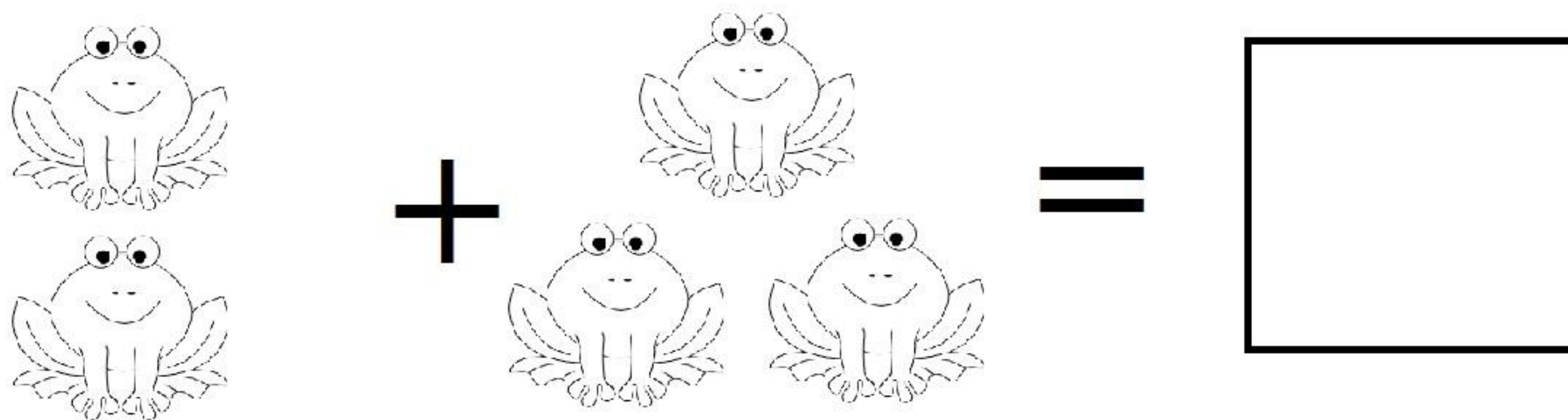



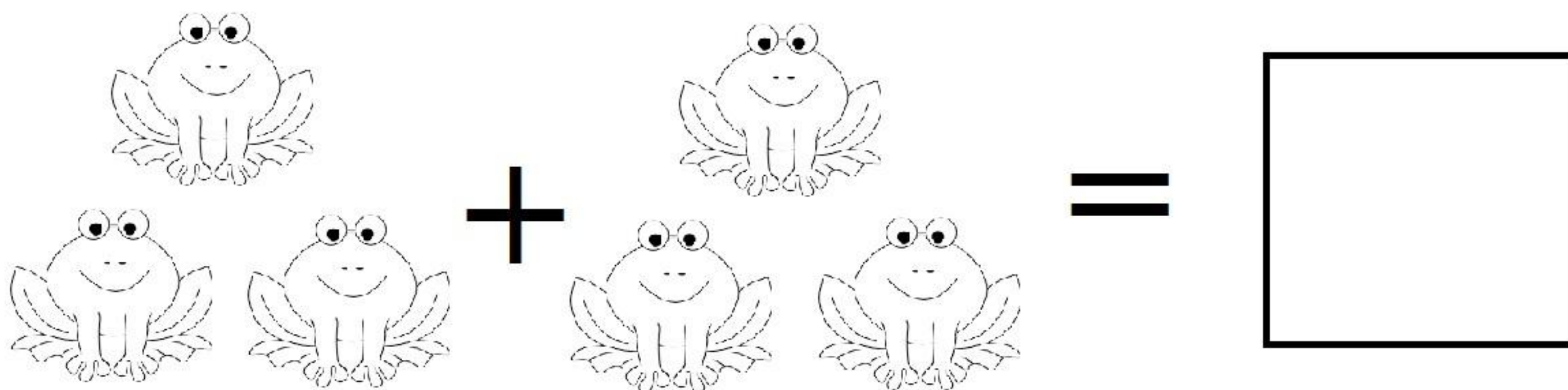
Policz żaby - W ramki wpisz odpowiednia kropki lub cyfrę.




Two frogs are shown on the left side of the equation. A plus sign is in the middle. On the right side of the plus sign, there are two more frogs. An equals sign follows, and then there is an empty square box for the answer.



Four frogs are arranged in a 2x2 grid on the left side of the equation. A plus sign is in the middle. On the right side of the plus sign, there is one frog. An equals sign follows, and then there is an empty square box for the answer.



One frog is on the top left and two frogs are on the bottom left of the equation. A plus sign is in the middle. On the right side of the plus sign, there is one frog on the top and two frogs on the bottom. An equals sign follows, and then there is an empty square box for the answer.



Two frogs are shown on the left side of the equation. A plus sign is in the middle. On the right side of the plus sign, there are two more frogs. An equals sign follows, and then there is an empty square box for the answer.